HOW MANY ROBBIE'S ARE THERE?

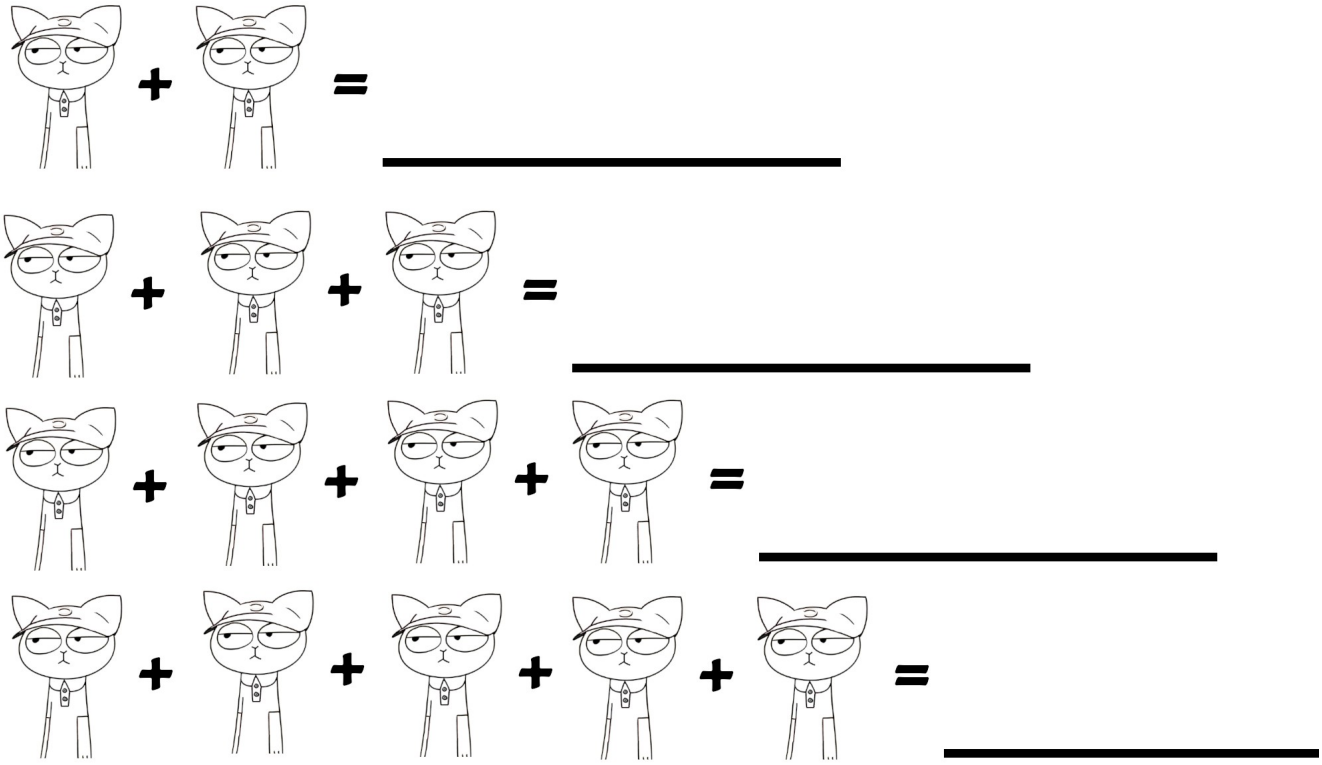

©2021 PFP Daily, part of NFT Creative Group. All rights reserved. PFPDaily.com